Let's examine the example. Let's show the row and column of the figure. And write the other coordinates according to the example.

	1	2	3	4	5	6	7
A							
B							
C							
D							
E							
F							

: 1 , D

:___ , ___

:___ , ___

:___ , ___

:___ , ___

:___ , ___